Add ’em Up

1.

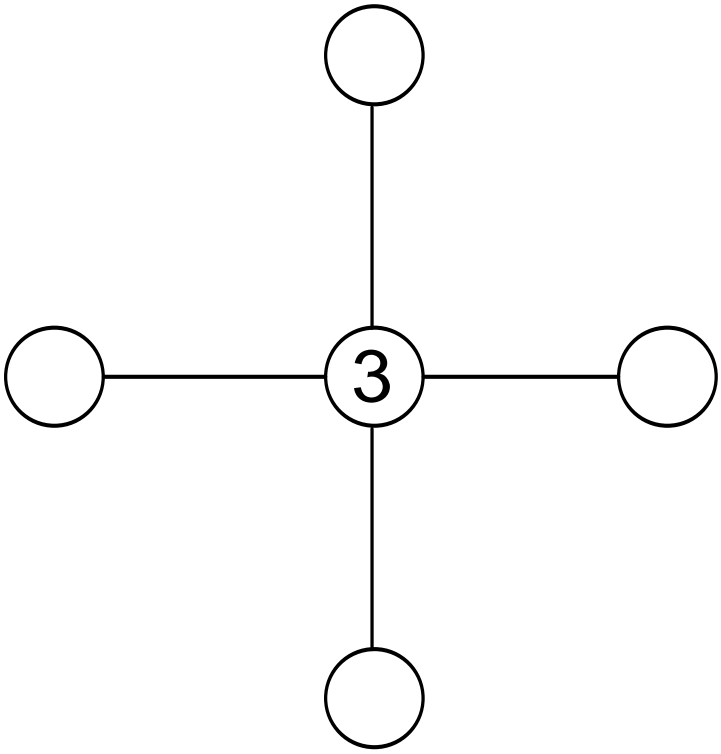

Can you place the numbers **1, 2, 4,** and **5** in the blank circles, so that each number row adds up to the same total?

Copyright © 1999, President and Fellows of Harvard College

2.

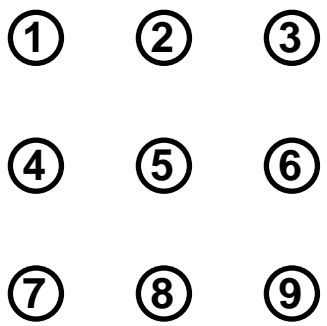

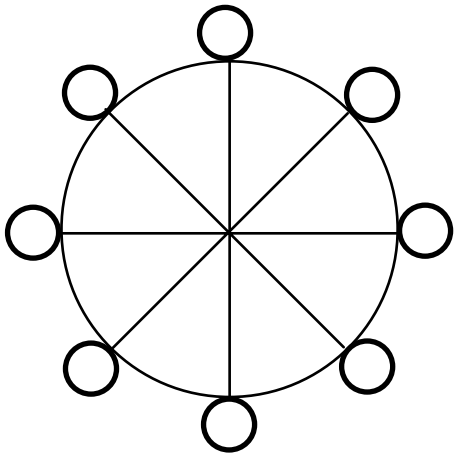

On the left are the numbers from **1** to **9**. Use eight of these numbers to fill the blank circles in the Big Wheel, so that when you add any two numbers connected by a line, you get **10**.

3.

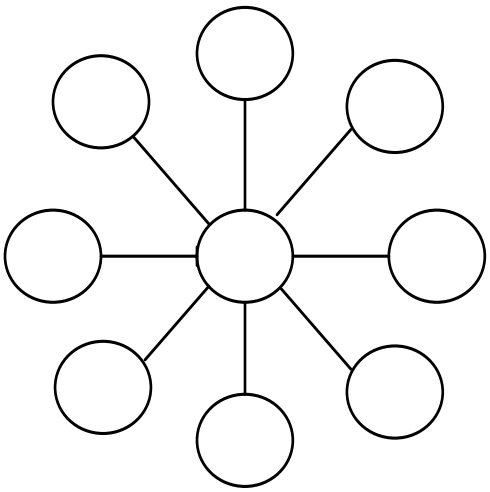

Here is a different kind of Big Wheel. Can you place each number from **1** through **9** in one of the blank circles, so that each number row adds up to the same total? Remember, you can use each number only once.

Copyright © 1999, President and Fellows of Harvard College

Extension:

4.

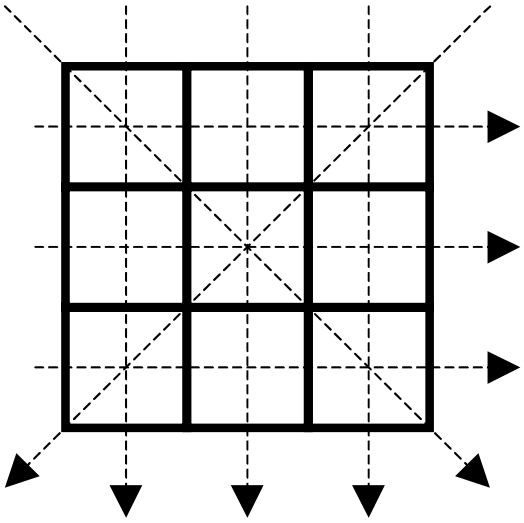

Place the numbers from 1 to 9 into the boxes of this table, so that every three numbers connected by a dotted arrow add up to the same total.

Copyright © 1999, President and Fellows of Harvard College